MATHS TEST PAPER
CLASS – I

Write the next three numbers:

5 _____	14 _____	35 _____	28 _____	45 _____
9 _____	21 _____	16 _____	39 _____	59 _____

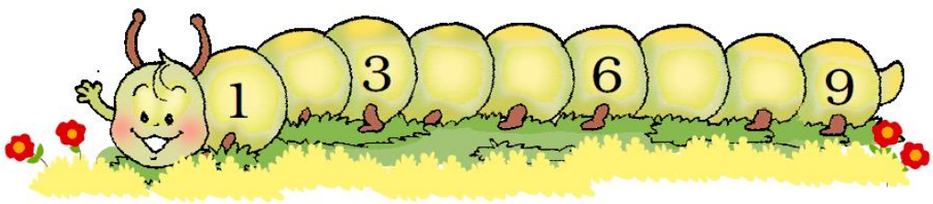

Write the missing number.

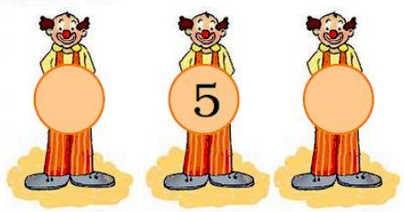

What comes before and after 5?

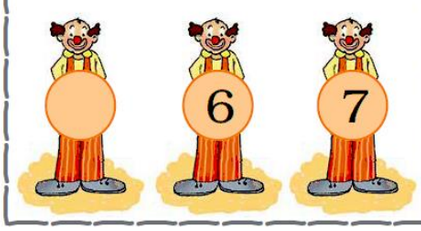

What comes before 6?

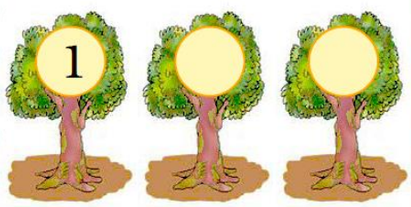

What comes after 1?

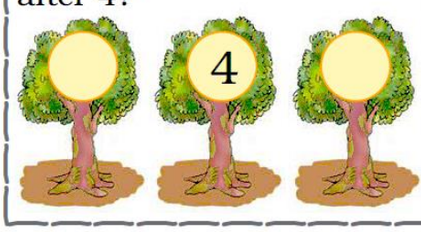

What comes before and after 4?

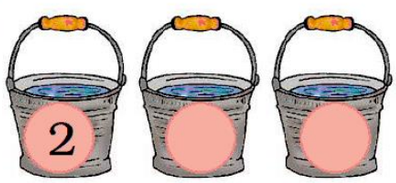

What are the next numbers?

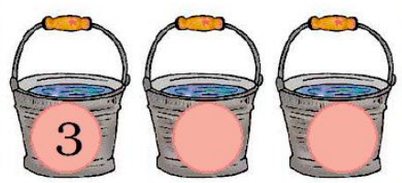

What are the next numbers?

Make groups of

4 bottles

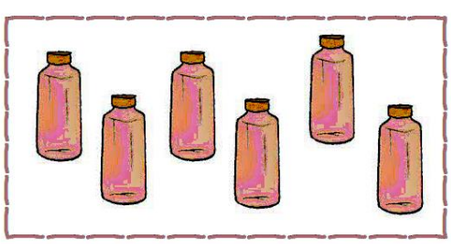

2 Drums

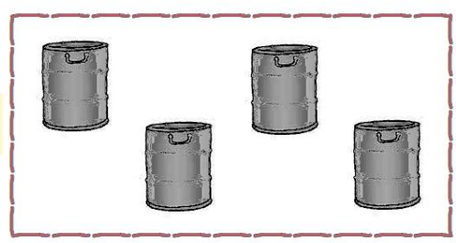

3 Trees

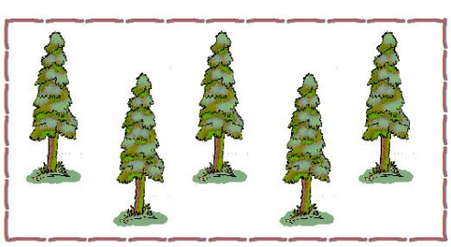

5 Lanterns

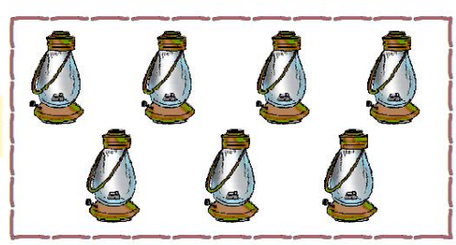

Count and Match

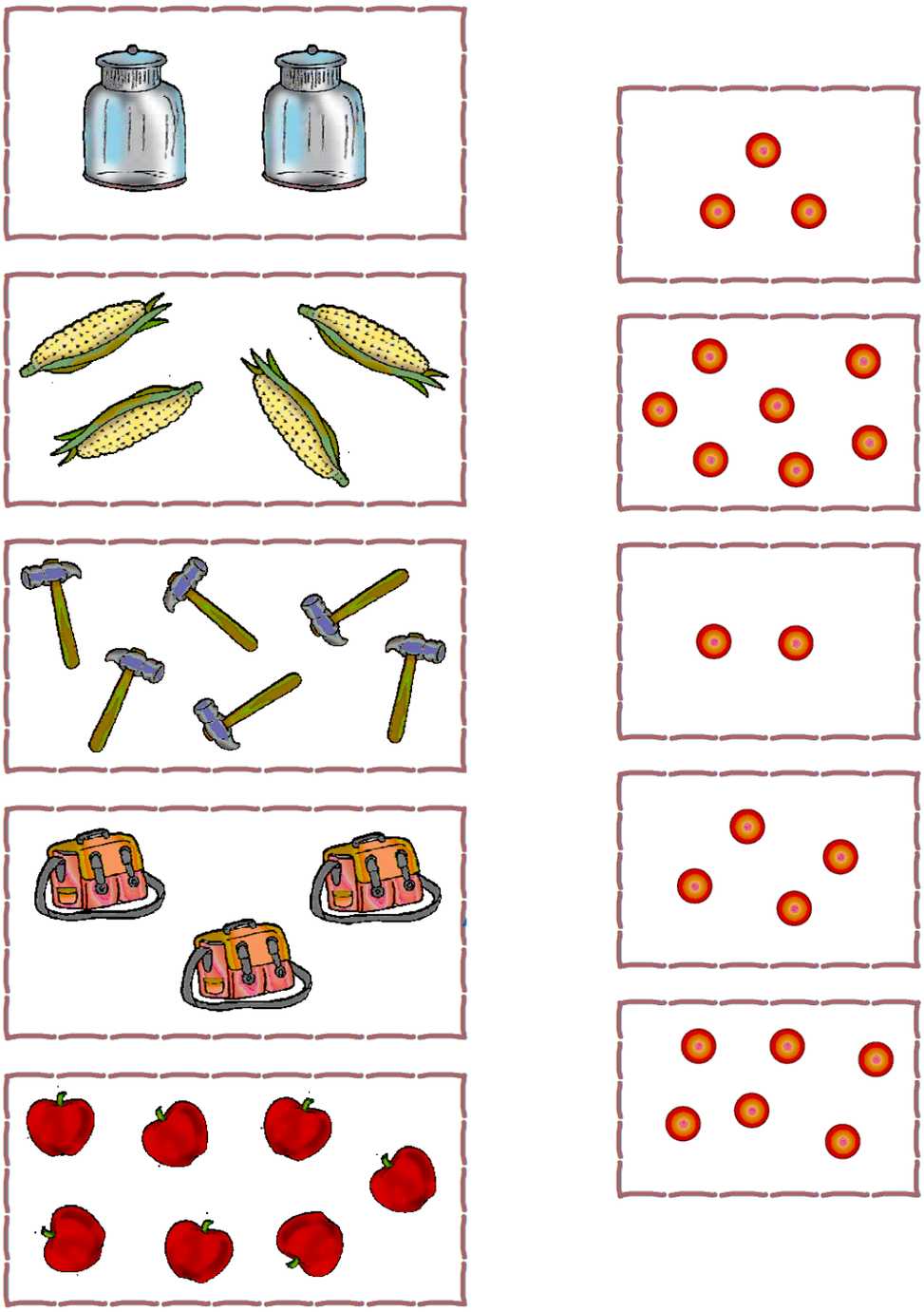

Count and match.

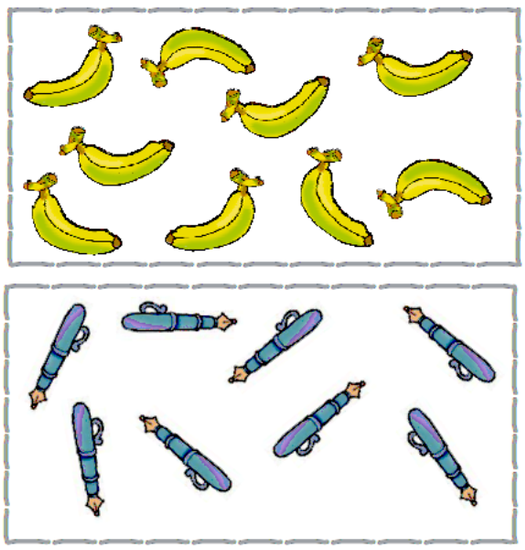

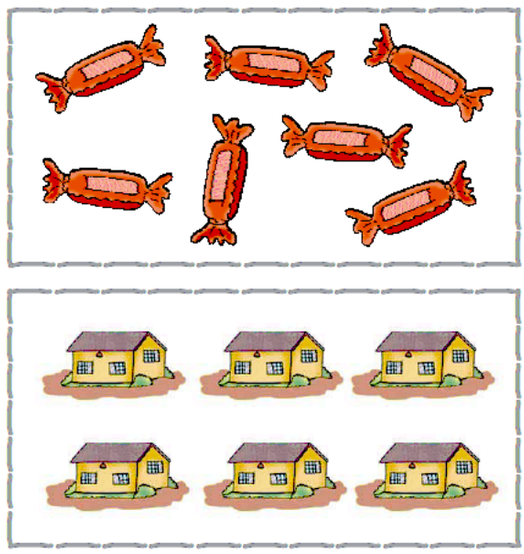

8

6

9

7

Count and Match

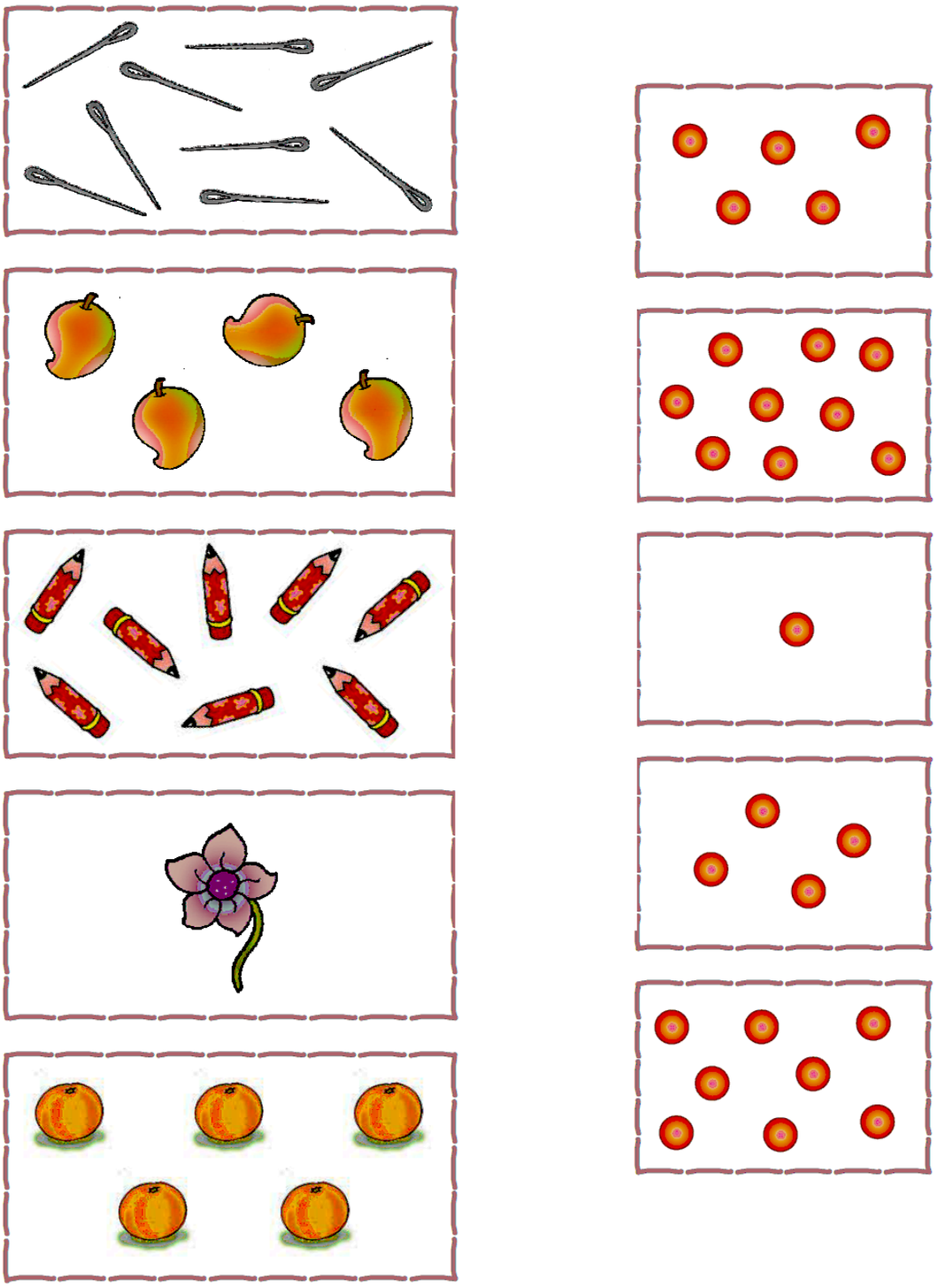

What comes before:

____ 20 ____ 21 ____ 11 ____ 10 ____ 19

____ 30 ____ 40 ____ 24 ____ 8 ____ 60

Write the numbers in words:

1		**3**	
5		**9**	
8		**7**	
4		**10**	
6		**2**	

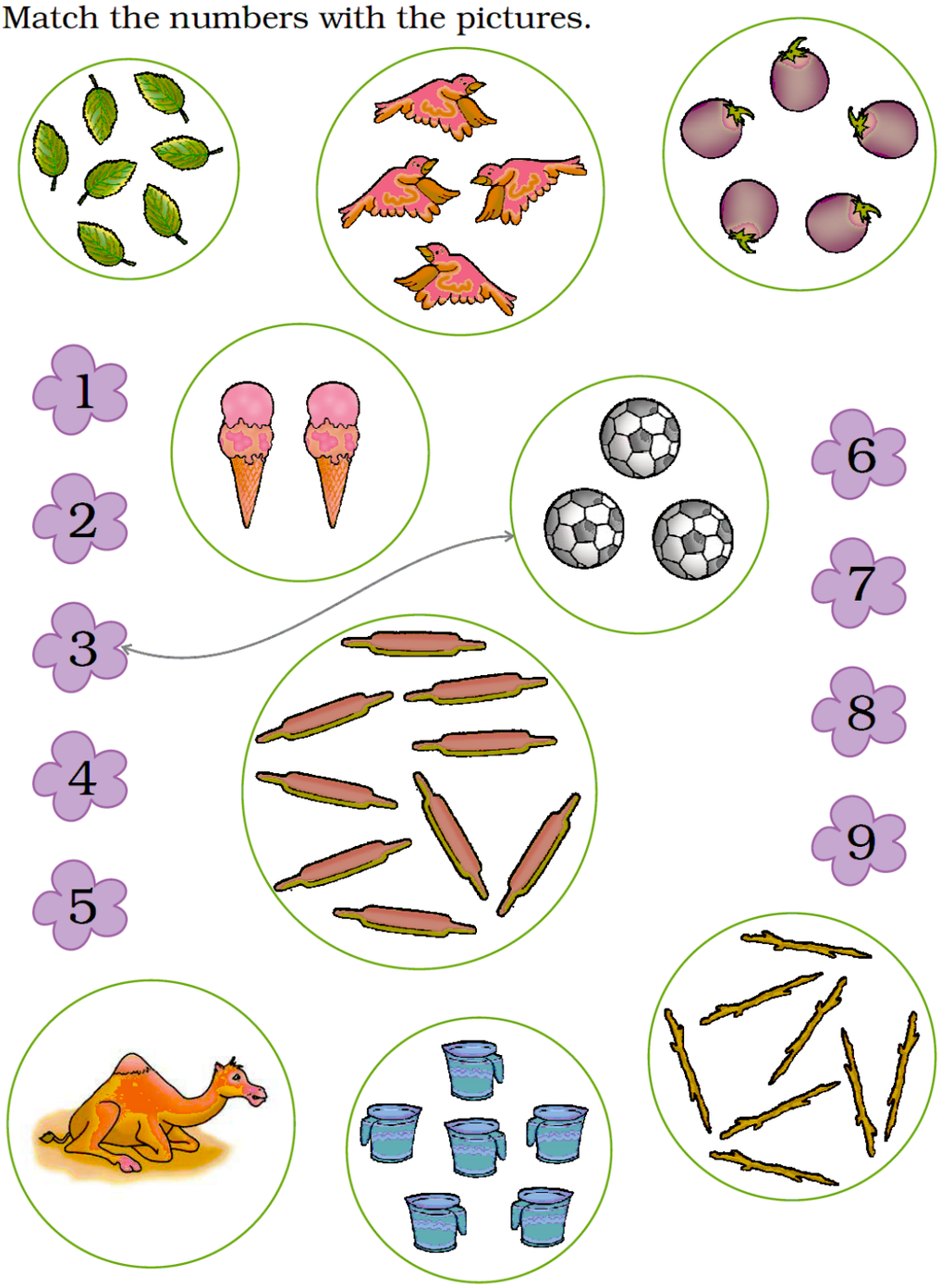

Match the numbers with the pictures.

Make groups of

7 Glasses

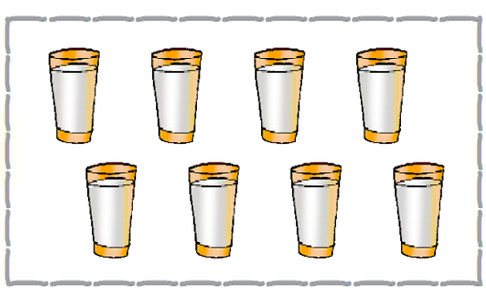

8 Potatoes

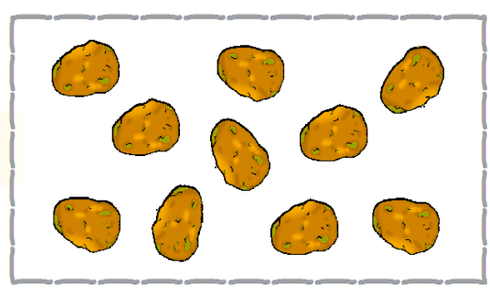

9 Ants

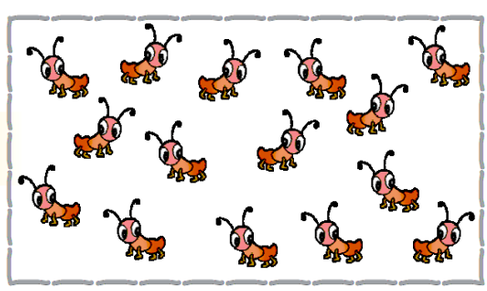